المركز الوطني للقياس
National Center for Assessment

نماذج اختبارات تجريبية

مقياس موهبة للقدرات العقلية المتعددة

المستوى الثالث

باللغة الإنجليزية

هيئة تقويم التعليم والتدريب
Education & Training Evaluation Commission
www.etec.gov.sa

(Level 3)

First: Verbal Reasoning and Reading Comprehension

1. Choose the pair of words that shows the same relationship as that of the pair of words in **BOLD.**

   MONEY : GOODS

   A sea -ship

   B key- knob

   C wood- saw

   D ticket- travel

2. **Fill in the space with a word that completes the sequence showing the same relationship as in the words above the line.**

   CHILD - TEENAGER - YOUTH
   STUDYING - …… - SUCCEEDING

   A teaching

   B writing

   C listening

   D learning

3. **If iron is heavier than sand and stones heavier than soil but lighter than sands. Which one of them is the lightest?**

A iron

B sands

C stones

D soil

4. **My neighbour grows in her garden different flowers such as lily, Jasmine and "cloo". Thus, "cloo"…….**

A is fast growing

B is highly priced

C smells good

D tastes good

5. **I have been reading about education systems in the best 20 countries. I found them to be serious and successful. I became convinced that failure education in any society is due to lack of strategy.**
According to the above paragraph, which of the following is correct?

A seriousness damages education

B compromise in education is beneficial

C education has natural quality

D seriousness increases the quality of education

Second: Mathematical and Spatial Reasoning

1. **The product of two numbers is 900. Their sum is greater than their difference by 30.**
   What is the largest number?

   A 15 B 30

   C 45 D 60

2.

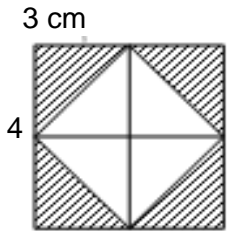

In the following figure, the total area of the shaded parts (in cm^2) is:

   A 6 B 8

   C 12 D 14

3.

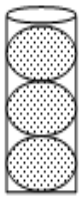

A cylindrical jar contains three glass balls each has a diameter of 2cm and their surfaces touch the inner side of the jar as shown below.
   What is the volume of the gap in the jar?

   A π B 2 π

   C 3 π D 4 π

4.

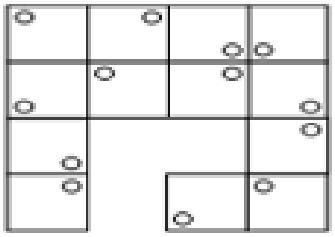

What is the missing piece in the following shape?

A 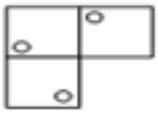

B 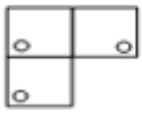

C 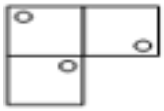

D 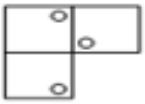

5.

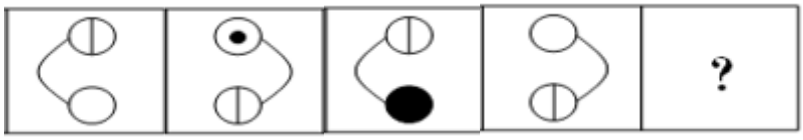

Which shape should replace the question mark?

A 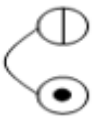

B 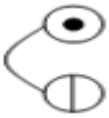

C 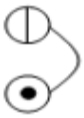

D 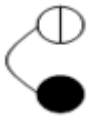

Third: Science and Mechanical Reasoning

1.

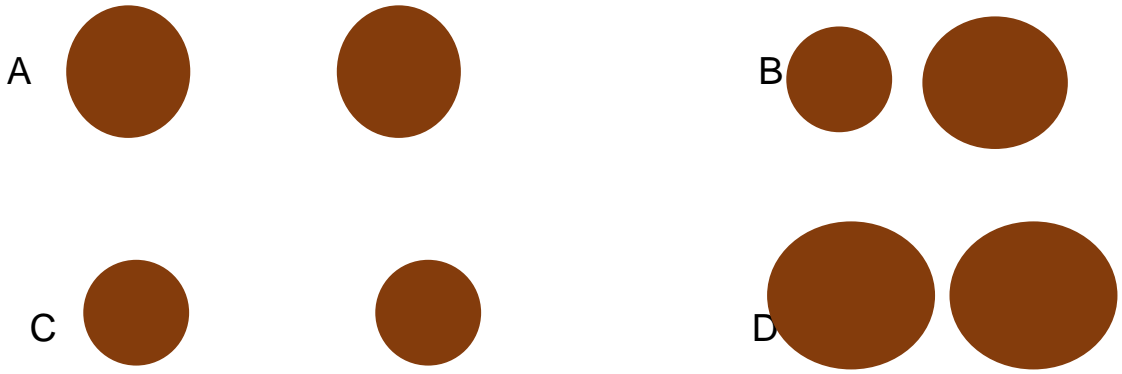

If all the following bodies are of the same matter, in which of them is the force of attraction the strongest?

2. **Which of the following represents a periodic change?**

A the growth of a child

B earthquakes

C storms

D sea waves

3.

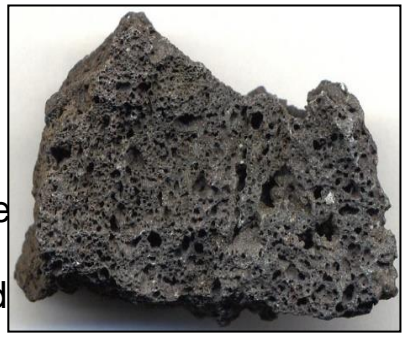

Why some volcanic rocks are porous (containing holes)?

A rocks contain gas bubbles during formation

B rain causes holes in these rocks

C small stones hit these rocks before they get coole

D insects use these rocks before they become hard

4. An experiment is carried out to investigate that a certain quantity of table salt dissolves more rapidly in hot water. The main variable in this experiment is…..

A process of salt dissolution

B degree of temperature

C quantity of salt

D quantity of solvent

5.

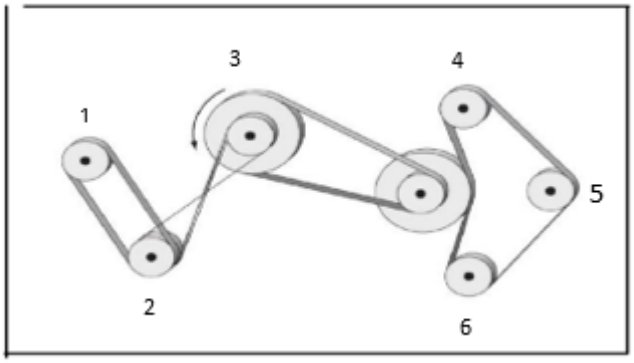

If pulley (3) moves in the direction of the arrow (anticlockwise) as shown below, how many pulleys will rotate in the opposite direction (clockwise)?

A 3

B 4

C 5

D 6

Fourth: Mental Flexibility

1.

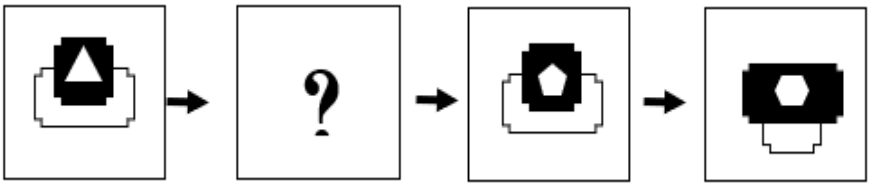

What shape should replace the question mark in the following pattern?

A 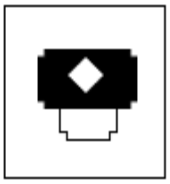

B 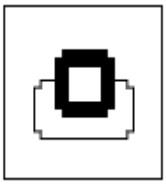

C 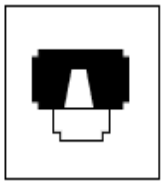

D 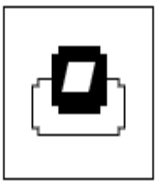

2. **The following question has one word followed by four pairs of words. Choose the pair that relates to this word.**

ORANGE

A pineapples - bananas

B cucumbers – tomatoes

C figs - dates

D apples - grapes

3. **A school bus transports 40 students every morning to their school. At the end of the school year, the number of students started to decrease at a rate of 10% of the students' total number each day. In which day their number will become 16?**

A fourth

B fifth

C sixth

D seventh

4. **My friend Khalid left his home in Riyadh to visit a certain capital city. After two days he called me, I told him that I was taking my lunch. He said I just finished taking my dinner. Which of the following capitals can we say that Khalid is calling from?**

A Jakarta

B Abu Dhabi

C Rabat

D London

5. **A frog fell in a water well that is 32 meters deep. It tried to leave the well by climbing 2 meters at daytime, but slipping 1 meter at night. In how many days will it be able to come out?**

A 29

B 30

C 31

D 32

المركز الوطني للقياس
National Center for Assessment

www.etec.gov.sa

هيئة تقويم التعليم والتدريب
Education & Training Evaluation Commission